Trigonometric Ratios

Unknown Angles

Worksheet 1

*To view the **lesson notes**, **tutorial(s)** and **answer key** scan the **QR Code** in the upper right hand corner or **click on the link in the header** of this page.*

For each of the triangles, shown below, find the unknown x (round your answer to 1 decimal place).

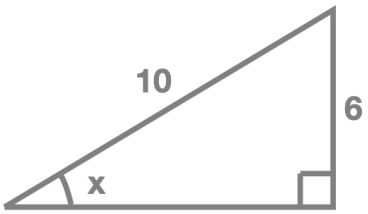

Triangle 1

Triangle 2

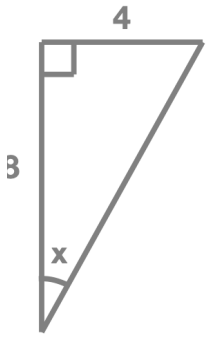

Triangle 3

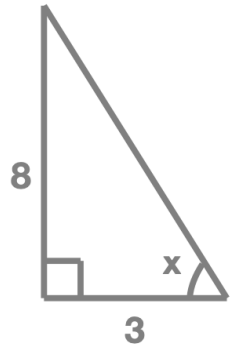

Triangle 4

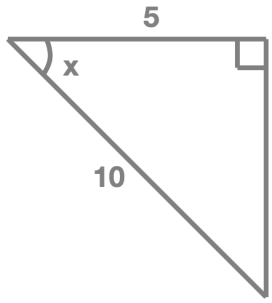

Triangle 5

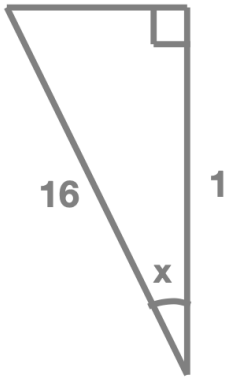

Triangle 6

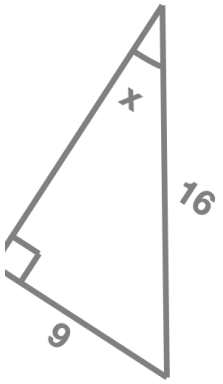

Triangle 7

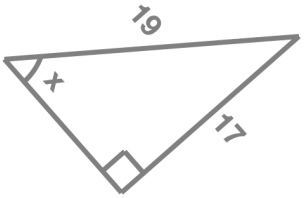

Triangle 8

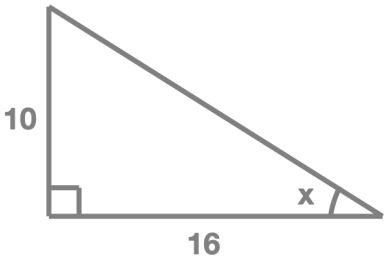